Name _____Date _____

Topic : Reading Histograms- Worksheet 1

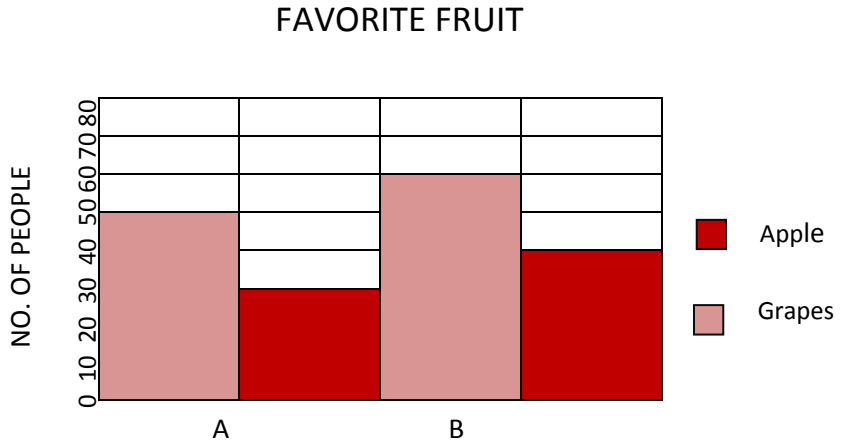

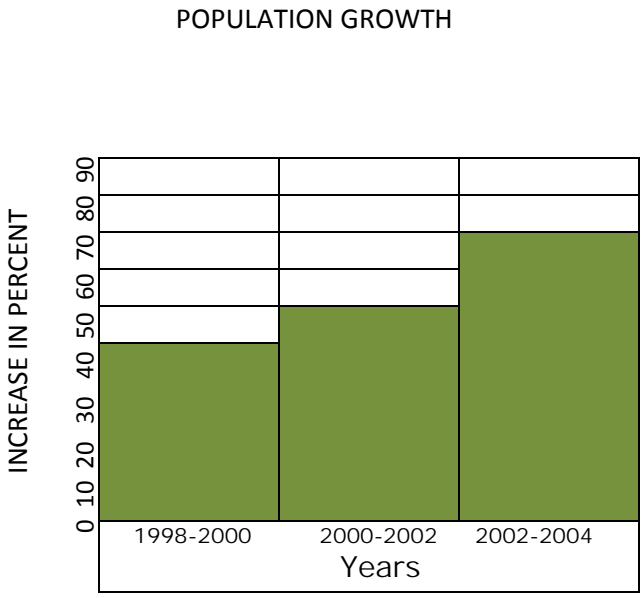

Use the graphs to answer the questions:

1. What is the number of people whose favorite fruit is in A?
2. What is the number of people whose favorite fruit is in B?
3. What is the total number of people whose favorite fruit is grapes?
4. What is the total number of people who have apple as their favorite fruit?
5. What is the difference in the number of people whose favorite fruit is apple and those who prefer grapes?
6. What is the population growth between the years 1998-2000?
7. What is the population growth in year 2002-2004?
8. What is the difference in the percentage of population growth in the years 00-02 and 1998-2000?
9. What is the difference in percent of population growth year 2002-2004 and 1998-2000?
10. What is the population growth in year 2000-2002?

Tons of Free Math Worksheets at: © www.MathWorksheetsLand.com

Name _____Date _____

Topic : Reading Histograms- Worksheet 2

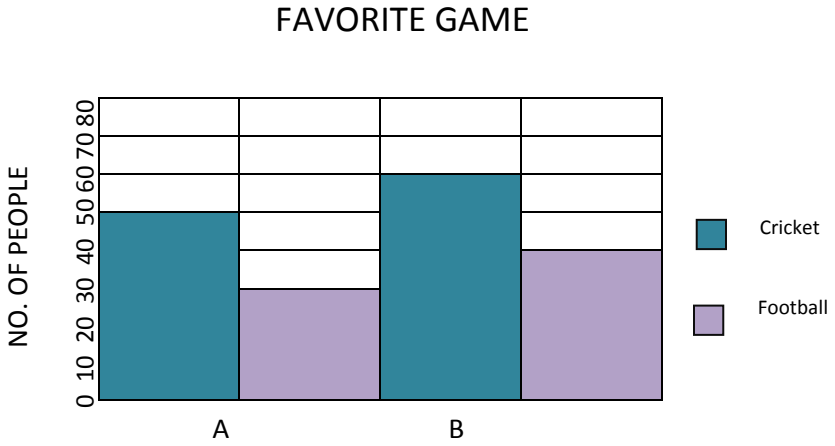

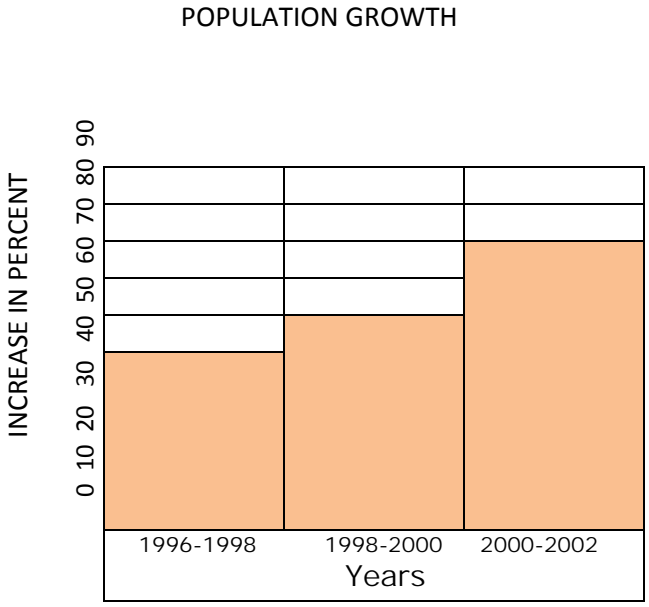

Use the graphs to answer the questions:

1. What is the number of people whose favorite games is A?
2. What is the number of people whose favorite games is B?
3. What is the total number of people whose favorite game is cricket?
4. What is the number of people whose favorite games is football?
5. What is the difference in the number of people whose favorite game is cricket and the other sport?
6. What is the population growth between the years 1996-1998?
7. What is the population growth in year 2000-2002?
8. What is the difference in the percentage of population growth in the years 1996-1998 and 1998-2000?
9. What is the difference in percent of population growth year 1998-2000 and 2000-2002?
10. What is the population growth in year 2000-2002?

Tons of Free Math Worksheets at: © www.MathWorksheetsLand.com

Name _____Date _____

Topic : Reading Histograms- Worksheet 3

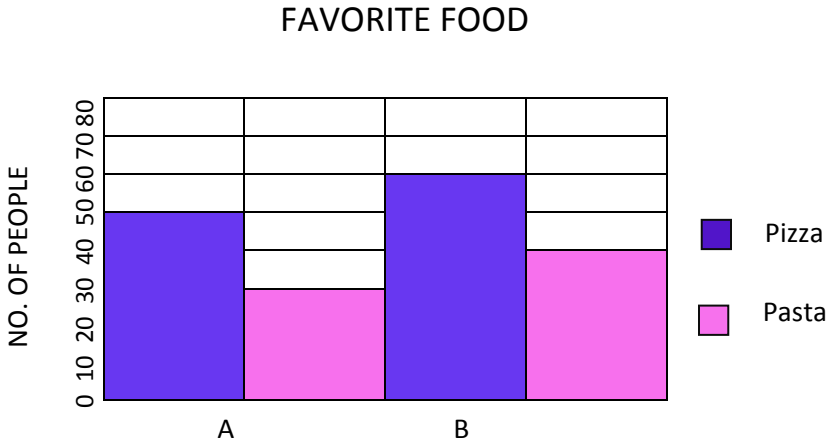

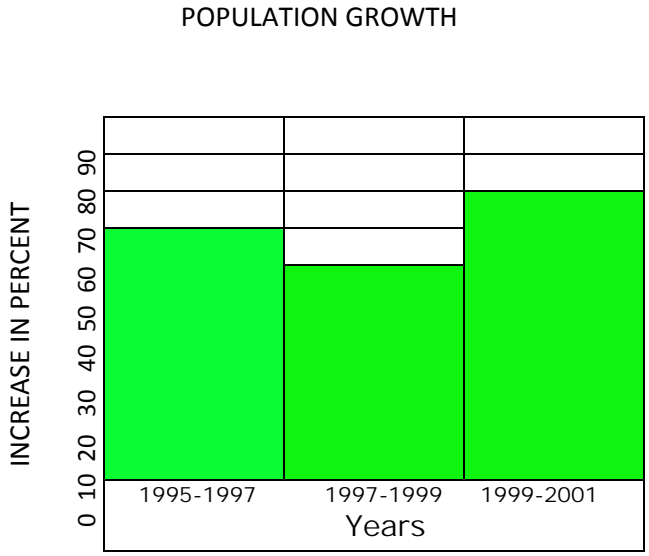

Use the graphs to answer the questions:

1. What is the number of people whose favorite food is A?
2. What is the number of people whose favorite food is B?
3. What is the total number of people whose favorite food is pizza?
4. What is the number of people whose favorite food is pasta?
5. What is the difference in the number of people whose favorite food is pizza and those that prefer pasta?
6. What is the population growth between the years 1995-1997?
7. What is the population growth in year 1999-2001?
8. What is the difference in the percentage of population growth in the years 1995-1997 and 1997 – 1999?
9. What is the difference in percent of population growth year 1997-1999 and 1999-2001?
10. What is the population growth in year 1997-1999?

Tons of Free Math Worksheets at: © www.MathWorksheetsLand.com

Name _____Date _____

Topic : Reading Histograms- Worksheet 4

Use the graphs to answer the questions:

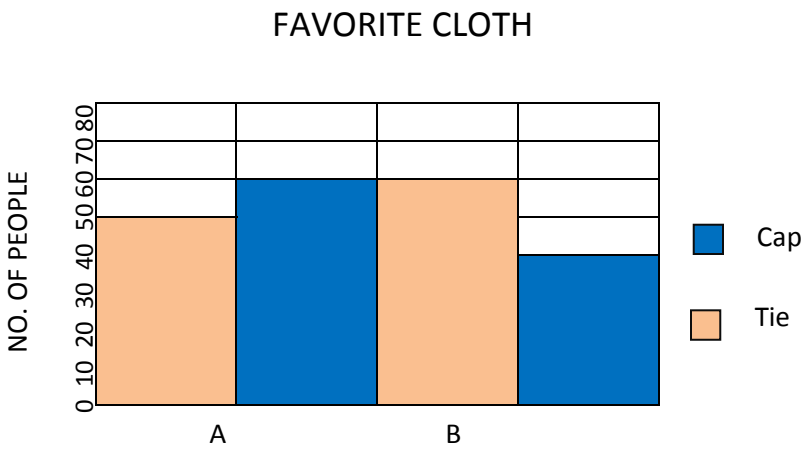

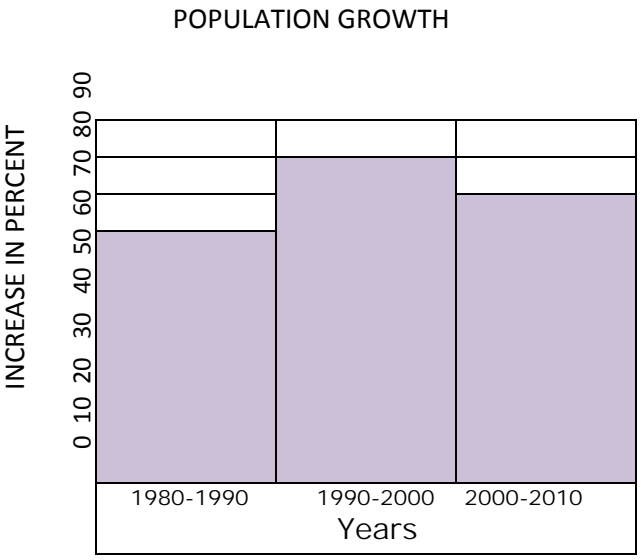

1. What is the number of people whose favorite cloth is in A?
2. What is the number of people whose favorite cloth is in B?
3. What is the total number of people whose favorite cloth is cap?
4. What is the number of people whose favorite cloth is tie?
5. What is the difference in the number of people whose favorite piece of clothing is a cap and those who prefer a tie?
6. What is the population growth between the years 1980-1990?
7. What is the population growth in year 2000-2010?
8. What is difference in percent of population growth year 1990-2000 and 2000-2010?
9. What is the difference in percent of population growth year 1980-1990 and 1990-2000?
10. What is the population growth in year 1990-2000?

Tons of Free Math Worksheets at: © www.MathWorksheetsLand.com

Name _____Date _____

Topic : Reading Histograms- Worksheet 5

Use the graphs to answer the questions:

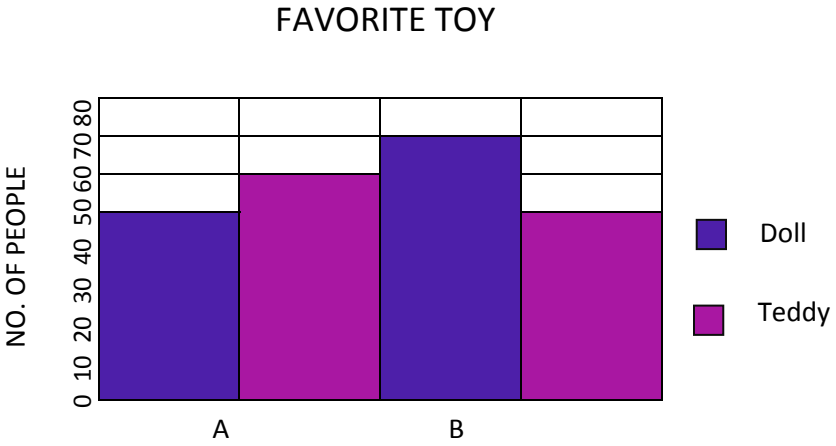

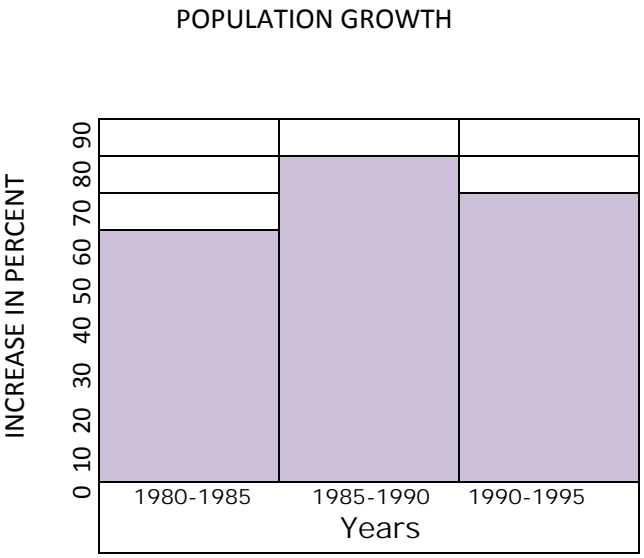

1. What is the number of people whose favorite toy is in A?
2. What is the number of people whose favorite toy is in B?
3. What is the total number of people whose favorite toy is a teddy?
4. What is the total number of people whose favorite toy is a doll?
5. What is the difference in the number of people whose favorite toy is a doll versus those who prefer a teddy?
6. What is the population growth between the years 1990-1995?
7. What is the population growth in year 1980-1985?
8. What is the difference in the percentage of population growth in the years 1985-1990 and 1990-1995?
9. What is the difference in the percentage of population growth in the years 1985-1990 and 1980-1985?
10. What is the population growth in year 1985-1990?

Tons of Free Math Worksheets at: © www.MathWorksheetsLand.com